Area Formula Quiz!

Homework:

BOOK:

p.64: 7-9 all,

p.65: 31-37all, 39, 41, 42

Find the perimeter of each figure.

7.

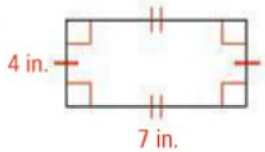

8.

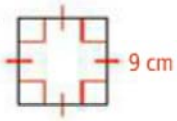

9. Fencing A garden that is 5 ft by 6 ft has a walkway 2 ft wide around it. What is the amount of fencing needed to surround the walkway?

Find the area of the shaded region. All angles are right angles.

See

31.

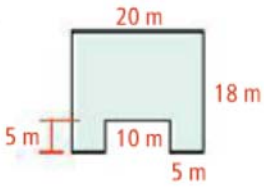

32.

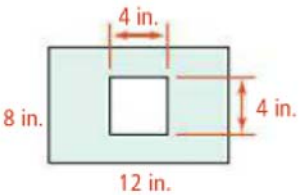

33.

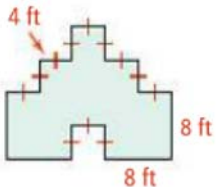

Home Maintenance **To determine how much of each item to buy, tell whether you need to know area or perimeter. Explain your choice.**

34. wallpaper for a bedroom

35. crown molding for a ceiling

36. fencing for a backyard

37. paint for a basement floor

39. a. What is the area of a square with sides 12 in. long? 1 ft long?
b. How many square inches are in a square foot?

41. The area of an 11-cm-wide rectangle is 176 cm^2. What is its length?

42. A square and a rectangle have equal areas. The rectangle is 64 cm by 81 cm. What is the perimeter of the square?